What time is it?

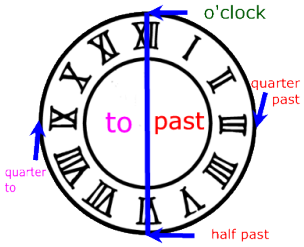

Task 1: Write the correct time into the boxes.

a) 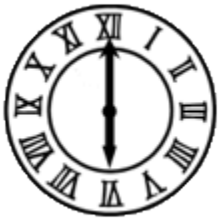

It's

b) 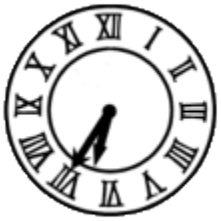

It's

c) 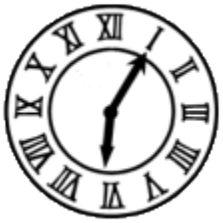

It's

d) 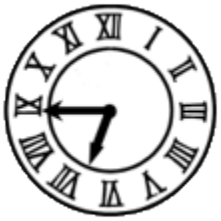

It's

e) 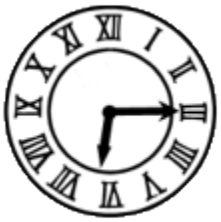

It's

f) 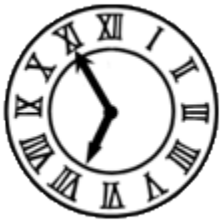

It's

g) 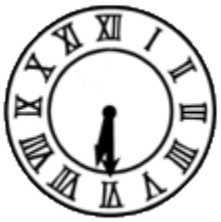

It's

h) 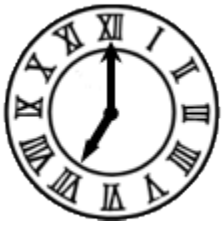

It's

Task 2: What time is it? Use numbers.

a)	07:17	
b)	17:03	
c)	11:01	
d)	08:28	
e)	02:59	

Task 3: Tell us about your day and draw the times into the clocks.

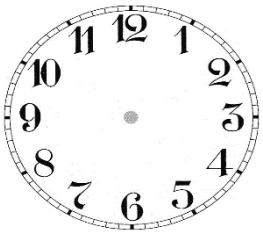

I get up at _____ in the morning.

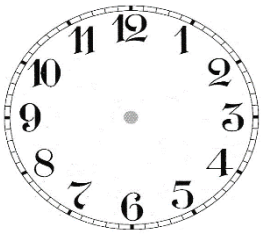

At _____ I have breakfast.

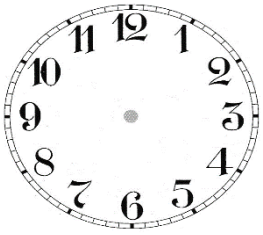

I leave the house at _____.

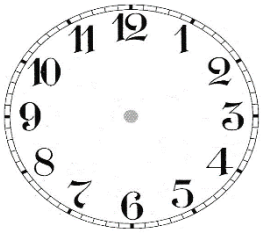

Then I come to school at _____.

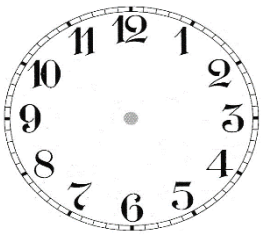

After school I come home at _____ in the afternoon.

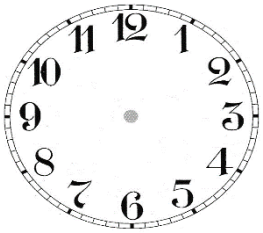

In the evening I,_____ at _____.

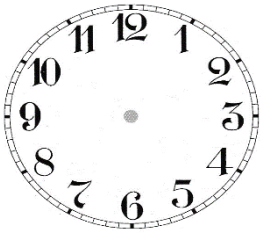

I go to bed at _____.

What time is it?

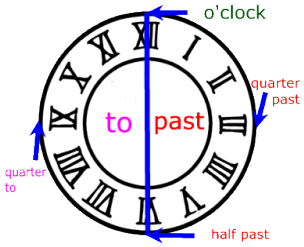

Task 1: Write the correct time into the boxes.

a)

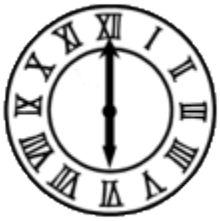

It's

6 o'clock

b)

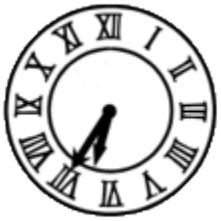

It's

twenty-five to seven.
(six thirty-five)

c)

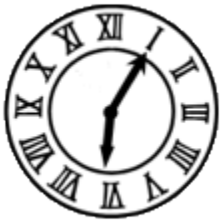

It's

five past six
(six – oh – five)

d)

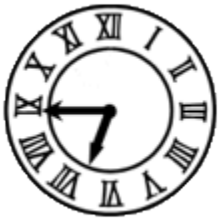

It's

(a) quarter to seven.
six forty-five.

e)

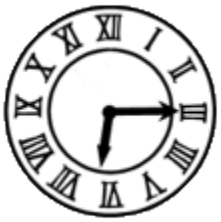

It's

(a) quarter past six.
(six fifteen)

f)

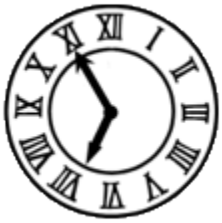

It's

five to seven.
(six fifty-five)

g)

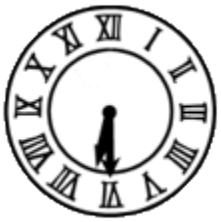

It's

Half past six.
(six thirty)

h)

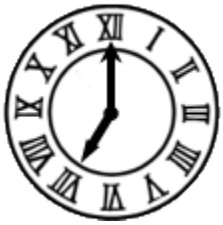

It's

seven o'clock.

Task 2: What time is it? Use numbers.

a)	07:17	It's seven seventeen.
b)	17:03	It's five – oh – three.
c)	11:01	It's eleven – oh – one-
d)	08:28	It's eight twenty-eight.
e)	02:59	It's two fifty-nine.

Task 3: Tell us about your day and draw the times into the clocks.

- INDIVIDUAL ANSWERS-

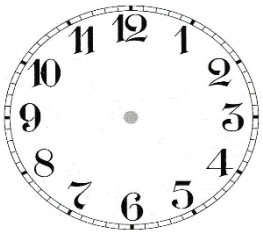

I get up at _____ in the morning.

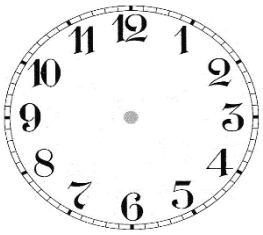

At _____ I have breakfast.

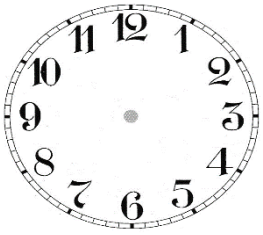

I leave the house at _____.

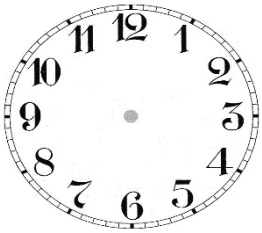

Then I come to school at _____.

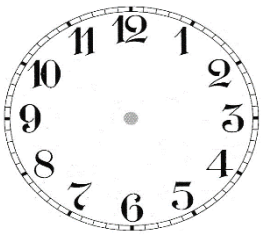

After school I come home at _____ in the afternoon.

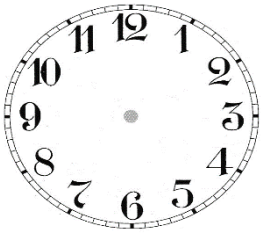

In the evening I,_____ at _____.

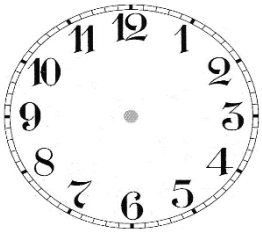

I go to bed at _____.